Grade 4: Bar Graph Practice Worksheet: Difficulty Level: Intermediate

Name: _____

Date: _____

1.

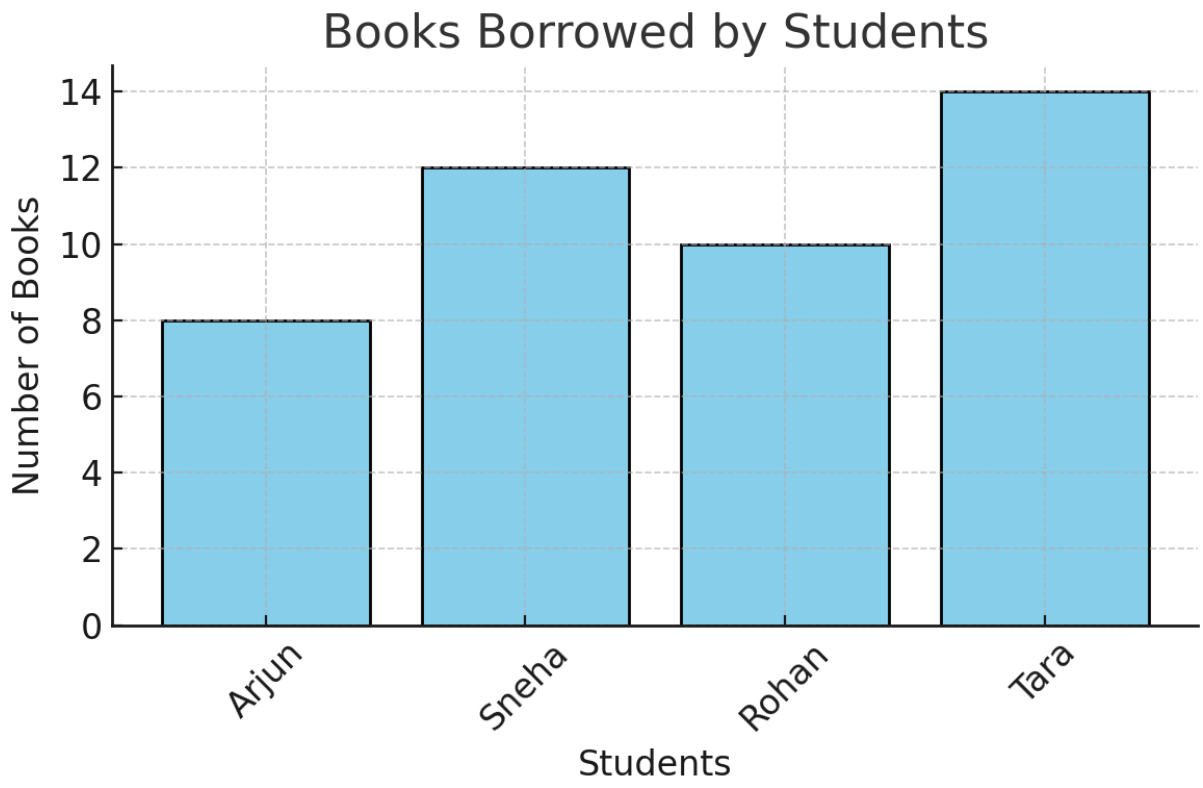

The bar graph below shows the number of books borrowed by students from the library.

Questions:

a) Who borrowed the most books?
b) How many books did Rohan borrow?

2.

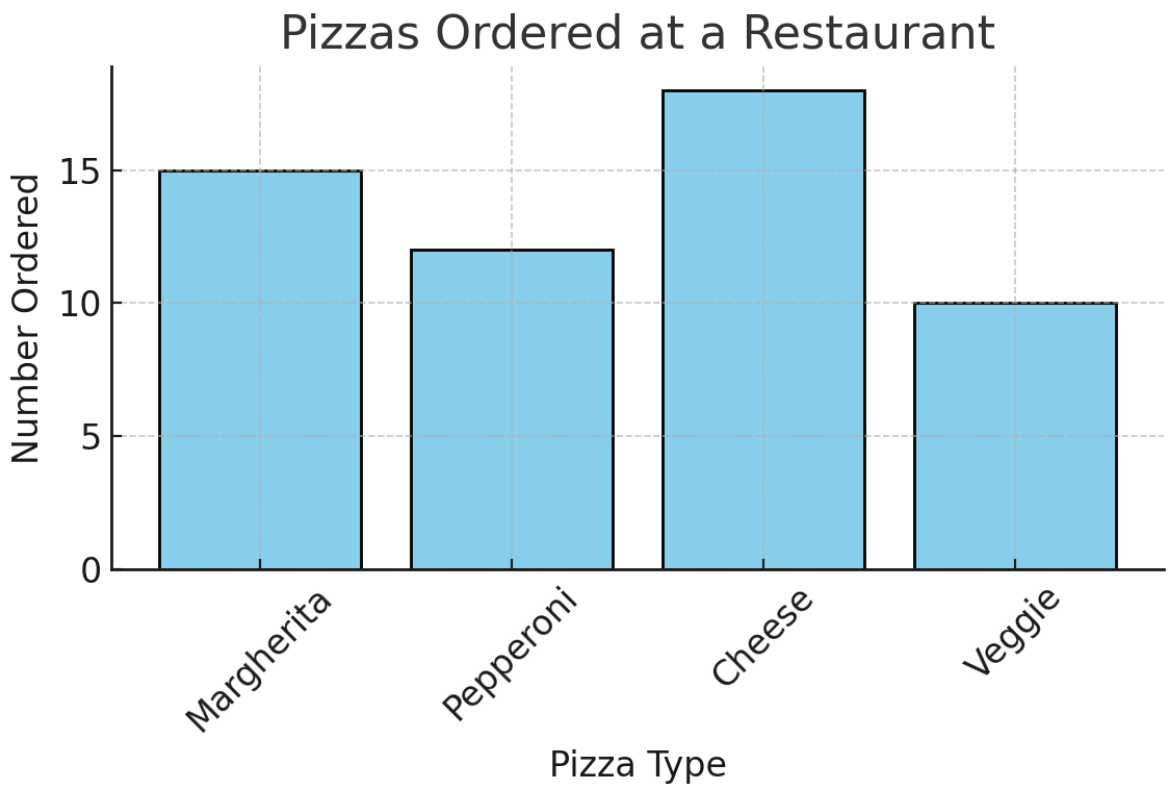

The bar graph below represents the number of pizzas ordered at a restaurant.

Questions:

a) How many more cheese pizzas were ordered than veggie pizzas?
b) Find the total number of Margherita and Pepperoni pizzas ordered.

3.

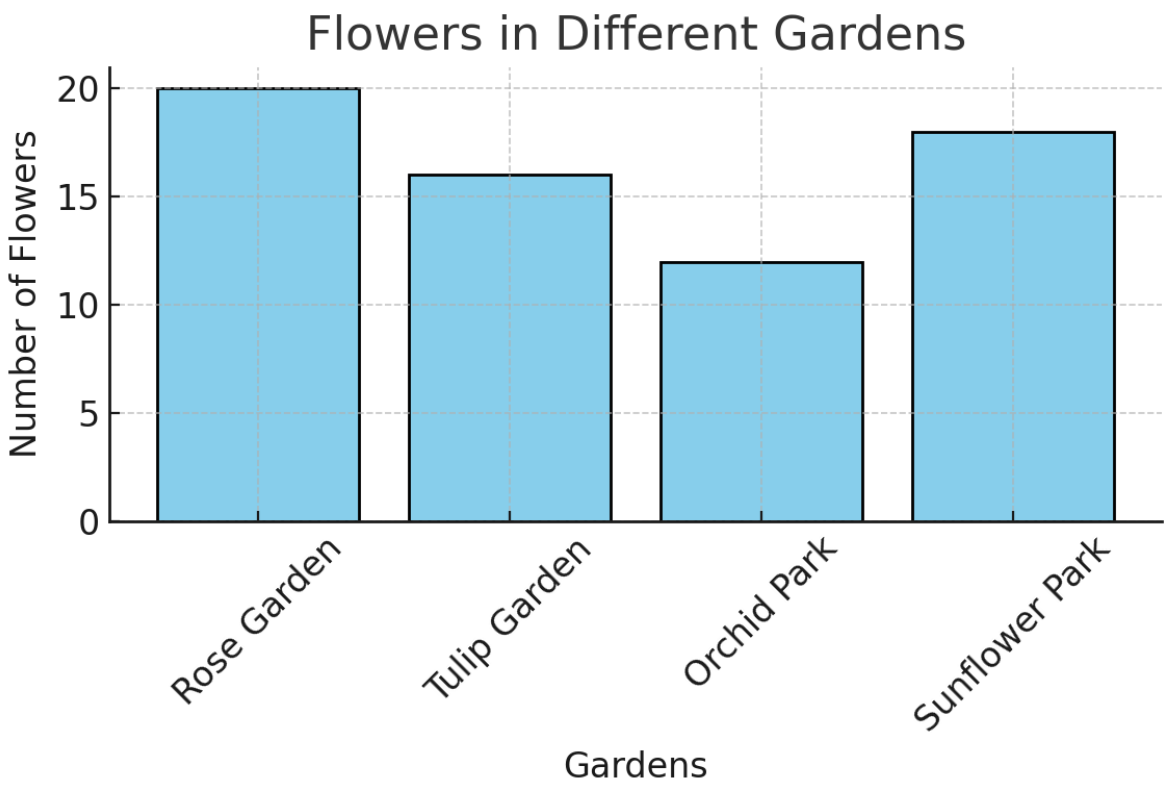

The bar graph below shows the number of flowers in different gardens.

Questions:

a) If 4 more flowers are added to Orchid Park, which two parks will have the same number of flowers?
b) Which two gardens together have exactly 32 flowers?

4.

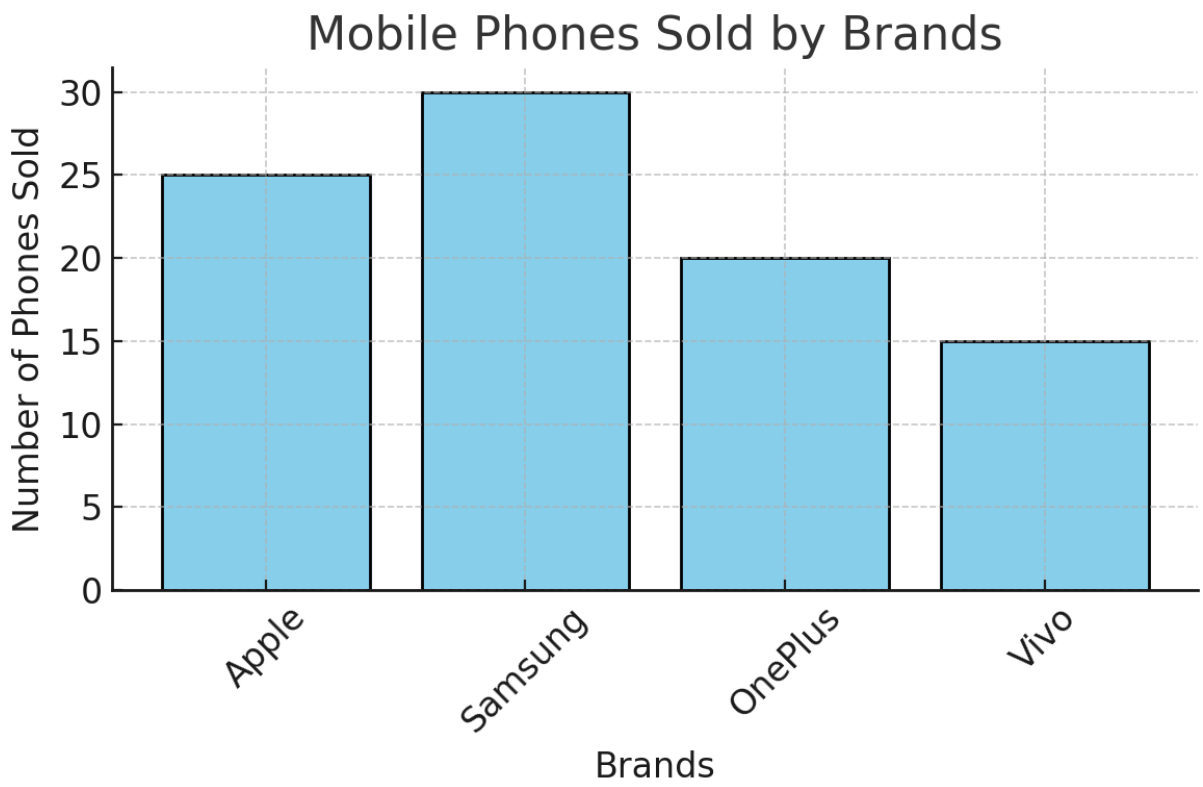

The bar graph below shows the number of mobile phones sold by different brands.

Questions:

a) If each phone costs Rs. 10,000, how much money was made from Samsung sales?
b) If Vivo sells 10 more phones, how many phones will they have sold in total?

—BE THE CHAMPION—